TAKSHSHILA
INSTITUTE OF PROFESSIONAL STUDIES

SAMPLE PAPER

POST GRADUATE PROGRAMME IN FASHION TECHNOLOGY

PAPER - I - GENERAL ABILITY TEST

Time Allowed: 2 Hours

Max. Marks: 120
Total Questions: 120

This test comprises of the following sub-tests.
(1) Quantitative Ability
(2) Communication Ability
(3) English Comprehension
(4) Analytical Ability
(5) General Knowledge and Current Affairs
(6) Thematic Apperception Test

(i) Each question carries one mark.
(ii) Answers are required to be marked only on the OMR/ICR Answer-sheet, which will be provided separately.
(iii) For each question, four alternative answers have been provided out of which only one is correct. Darken the appropriate circle in the Answer-sheet by using Ball pen only on the best alternative amongst (a), (b), (c) or (d).

1. Every triangle must have at least:
(a) 1 acute angle (b) 3 acute angles (c) 2 acute angles (d) no acute angle

2. The condition, which does not determine the congruence of 2 triangles, is:
(a) SAS (b) AAS (c) SSS (d) AAA

3. $\sin(2n\pi + \theta)$, where, n is a natural number which is equal to
(a) $-\sin\theta$ (b) $\sin\theta$ (c) $\cos\theta$ (d) $-\cos\theta$

4. A man buys 2 articles for a total cost of Rs.1600. By selling one article for 4/5th of its cost and the other for 5/4th of its cost, he makes a profit of Rs. 200 on the whole transaction. The cost prices of the articles are:
(a) 494.9, 1105.1 (b) 444.4, 1155.6 (c) 398.6, 1201.4 (d) 466.6, 1133.4

5. If 8 men or 11women can reap a field in 34 days how long will 5 men and 7 women take to reap it?
(a) 32 days (b) 30 days (c) 27 days (d) 24 days

6. If a receptionist received an annual income of Rs. 88000, which is 10% more than the previous year. What was her income last year?
(a) Rs. 76000 (b) Rs. 80000 (c) Rs. 96000 (d) Rs. 72000

7. Two numbers are said to be 'CO-PRIME'
(a) If both are prime numbers (b) If they do not have a common factor other than 1.

TAKSHSHILA

(c) If both are not prime numbers (d) If they have common factor 1

8. $(25 \times 25 + 131 \times 131) =$
(a) 17876 (b) 35752 (c) 17786 (d) 35572

9. $\left(\frac{1}{\sqrt{2}} - \frac{1}{\sqrt{8}}\right)^2 =$
(a) 9/8 (b) ½ (c) 1/8 (d) 1/12

10. Average of two numbers is 52 and their difference is 40. They are
(a) 23 and 72 (b) 32 and 27 (c) 23 and 27 (d) 32 and 72

11. If 2A = 3B = 4C then A:B:C is
(a) 4:3:6 (b) 6:4:3 (c) 2:3:4 (d) 1:2:3

12. What percent of 7.2 kg are 18 g?
(a) 25 % (b) 2.5 % (c) $2/5$ % (d) 0.25 %

13. The rates of S.I. in 2 banks A and B are in the ratio of 5:4. A person wants to deposit his total savings in 2 banks in such a way that he receives equal half yearly interest from both. Then his deposits in the savings account in banks A and B will be in the ratio:
(a) 1 : 2 (b) 3 : 4 (c) 4 : 5 (d) 5 : 4

14. Walking at ¾ of his usual speed, a man is late by 2 ½ hrs. The usual time would have been
(a) 5 ½ hrs (b) 2/3 hrs (c) 7 ½ hrs (d) 6 hrs

15. A train 300 m long crossed a platform 900m long in 1 min 12 sec. The speed of the train in (km/hr) is
(a) 60 (b) 50 (c) 24 (d) 42

16. The difference between the circumference and the radius of a circle is 37cms. The area of the circle is
(a) 154 cm^2 (b) 148 cm^2 (c) 259 cm^2 (d) 182 cm^2

17. The surface area of a cube is 1734 Sq. cm. Its volume is
(a) 4913cm^3 (b) 2714cm^3 (c) 4096cm^3 (d) 4197cm^3

18. $3ab^2 + 3a^2b - 10ab^2 + 5ab =$
(a) $15ab + 7ab^2$ (b) $5ab - 7ab^2 + 3a^2b$ (c) $3a^2b - 3ab^2$ (d) $5ab + 10a^2b$

19. The graph of a quadratic function is a
(a) Hyperbola (b) Circle (c) Straight line (d) Parabola

20. In the Harmonic progression the reciprocal of the terms are in
(a) Integer set (b) Complex numbers set
(c) Geometric Progression (d) Arithmetic Progression

21. Two sets A and B are equal if
(a) $A \subset B$ or $B \subset A$ (b) $A \subset B$ and $B \subset A$
(c) $A \subset U$ and $B \subset U$ (d) $A \cap B = \Phi$

22. The characteristic of log (2.5628) is
(a) 3 (b) 2 (c) 1 (d) 0

TAKSHSHILA

23. Two chords, chord1 and chord 2 are at the same distance from the centre of a circle. Then their lengths are
(a) chord 1 > chord2 (b) chord 1 = 2 chord 2 or chord 2 = 2 chord1
(c) Equal (d) chord 2 < chord1

24. $\int (x^2 + \cos x)dx =$
(a) $\frac{1}{3}x^3 + \sin x + c$ (b) $2x - \sin x + c$ (c) $\frac{1}{3}x^3 + \cos x + c$ (d) $x^2 + \sin x + c$

25. $\frac{d}{dx}(\sqrt{x^2+2}) =$
(a) $\frac{x}{\sqrt{x^2}}$ (b) x^2 (c) $\frac{x}{\sqrt{x^2+2}}$ (d) x

26. A man can row upstream at 6kmph and downstream at 8 kmph. Find man's rate in still water and the rate of current.
(a) 7 and 5 km/h (b) 7 and 2 km/hr (c) 5 and 3 km./hr (d) 3 and 6 km/hr

27. The price of 483 mangoes is Rs:1500. What will be the approximate price of 6 dozens of mangoes?
(a) Rs. 223 (b) Rs. 300 (c) Rs.250 (d) Rs. 350

28. A monthly installment of Rs. 200 is required to be paid for repayment of an interest free loan in 60 months. If it is decided to pay it in 50 months, how much will be the monthly installment in rupees?
(a) 200 (b) 240 (c) 420 (d) 400

29. Five oranges and four mangoes cost as much as three oranges and seven mangoes. The ratio of the cost of one orange to that of one mango is
(a) 3:2 (b) 2:3 (c) 3:1 (d) 2:1

30. If the diameter of the cylinder is 28cm and its height is 20cm.Then total surface area is:
(a) 2929 cm^2 (b) 2299 cm^2 (c) 2992 cm^2 (d) 2993 cm^2

31. (AUB)′=
(a) A′ U B′ (b) $A \cap B$ (c) $A' \cap B'$ (d) A′ U B

32. If A = i log (2 + √3) then cos A = ?
(a) cos h [$\cos h^{-1}(2)$] (b) 0 (c) ½ (d) cos h (2)

33. A rectangular carpet has an area of 120 sq. m and a perimeter of 4.6 m. The length of its diagonal is
(a) 17m (b) 27m (c) 15m (d) 20m

34. If the circumference of a circle is 352m, then its area is
(a) 9586 sq. m (b) 9685 sq. m (c) 9856 sq. m (d) 9568 sq. m

35. Find the volume and surface area of a sphere of radius 10.5 cm.
(a) 4581 cm^3, 1368 cm^2 (b) 4851 cm^3, 1386 cm^2
(c) 4800cm^3, 1380 cm^2 (d) 4500cm^3, 1360 cm^2

36. $0.653 \times 20.0052 =$
(a) 0.0033956 (b) 0.33956 (c) 0.033956 (d) 0.00033956

TAKSHSHILA

37.

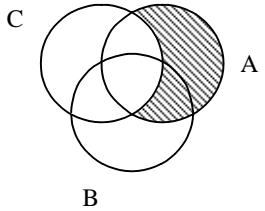

The shaded portion in the Venn diagram shown represents

(a) $A \cap (B \cup C)$
(b) $A \cup (B \cap C)$
(c) $A \cap (B \cap C)$
(d) $A \cup (B \cup C)$

38. In a square matrix of order 3 having a row of zeroes, the determinant of that matrix is:
(a) 2 (b) 1 (c) –2 (d) 0

39. The locus of the centre of the circle touching both the arms of an acute angle is:
(a) A circle (b) Bisector of the angle (c) A parallelogram (b) Concentric circle

40. For a given distribution, $\delta_1 = 32$, $\delta_2 = 48$, C = 8 and $\ell = 11.5$, then mode =?
(a) 13.7 (b) 14.7 (c) 15.7 (d) 16.7

41. The probability that a non-leap year has 53 Sundays is:
(a) $\frac{2}{7}$ (b) $\frac{6}{7}$ (c) $\frac{3}{7}$ (d) $\frac{1}{7}$

42. How many arrangements can be made out of the letters of the word EXCEED?
(a) 240 (b) 360 (c) 120 (d) 60

Direction (Q. Nos. 43-47): Each of the following sentences has been divided into 4 parts – (a), (b), (c), (d). One of them has an error. Choose the one with the error.

43. The sooner you arrive/ the faster / we can accomplish the task together. / No error.
(a) (b) (c) (d)

44. The suit she is wearing / her own creation / in terms of design, stitched by a tailor/ No error.
(a) (b) (c) (d)

45. Reema and her mother worked very hard for months/ and ploughed barren land / to sow rice for the
(a) (b) (c)
winter./ No error.
(d)

46. One who do not value / elders advice / is bound to suffer./ No error.
(a) (b) (c) (d)

47. The citizen of Hyderabad / prospered under / the leadership of Mr. Babu. /No error.
(a) (b) (c) (d)

Direction (Q. Nos. 48-52): Fill in the blanks with words/phrases that best completes the sentence.

48. My reqirement was not met ……
(a) to (b) with (c) on (d) at

49. Apparently he was feeling …. With himself apparently.
(a) angrily (b) anger (c) disgusted (d) none of these

50. The expensive medicine was recommended to the patient by.

TAKSHSHILA

(a) a doctor (b) friend (c) druggist (d) none of these

51. She had just… down to rest.
(a) lied (b) lain (c) lay (d) laid

52. The day we started this journey, Ramu ….flu
(a) catched (b) caught (c) picked (d) none of these

Direction (Q. Nos. 53-57): Each of the following words in capitals is followed by four choices. Choose the one nearest to it in meaning..

53. INTRINSIC
(a) inborn (b) bearable (c) complex (d) none

54. PANDEMONIUM
(a) big crowd (b) joy (c) utter confusion (d) bliss

55. IRKSOME
(a) itching (b) troublesome (c) boring (d) none

56. LUDICROUS
(a) glaring (b) funny (c) absurd (d) serious

57. EMULATE
(a) oppose (b) original (c) ornament (d) imitate

Direction (Q. Nos. 58-62): Each of the following words in capitals is followed by four choices. Choose the one opposite in meaning to it.

58. DEMURE
(a) modest (b)reserve (c) opaque (d) haughty

59. ETIQUETTE
(a) behaviour (b) conduct (c) illmannered (d) manners

60. ENERVATE
(a) upset (b) untune (c) discomfit (d) strengthen

61. FLAG
(a) signalize (b) mark (c) droop (d) erect

62. DENSITY
(a) rarity (b) intelligence (c) clarity (d) brightness

Direction (Q. Nos. 63-67) Read the passage carefully and answer the questions based on it.

PASSAGE

The emancipated women may enjoy rank, wealth, position, may even knowledge; they may know French and play on the organ but what then? They do not know what to do with themselves. They rush here and there among outward things, pushing, carrying, dragging, busy trying this knot and untying the other, blaming this person and cursing another. They sulk, they sneer, they scold and complain bitterly against all and sundry that the elements are unfriendly and they are not having a nice time. They waste their emotions on vulgar trivialities, and the frippery and the tinsel absorb all their energies. When they escape into solitude, they have a strained, harassed, haunted, nervous look. A nameless sadness weighs them down and they overtake them. Life has become what we see in pictures and Cinemas- an idiot's tale, full of pain and piffle, which signifies nothing.

63. According to the writer what is wrong with the emancipated women?
(a) They don't enjoy their rank, wealth and position
(b) They do not know what to do with themselves

TAKSHSHILA

(c) They know French but play on the organ
(d) None of the above

64. Which meaningless activities do they indulge in?
(a) They learn French
(b) They plan on the organ
(c) Both (a) and (b)
(d) None of the above

65. What is their chief complaint in life?
(a) They are not having a nice time
(b) They blame one and curse others
(c) They rush here and there among outward things
(d) None of the above

66. What do they waste their energy on?
(a) On vulgar trivialities
(b) on seeing pictures
(c) On wearing beautiful clothes
(d) None of the above

67. What do they do in their solitude?
(a) They feel harassed and nervous
(b) They become delirious and deranged
(c) Both (a) and (b)
(d) None of the above

Direction (Q. Nos. 68-77): Read the passage carefully and answer the questions based on it.

PASSAGE

To be sure, one-third of the accumulated debts of the Third World is attributable to arms imports. Forty developing countries have thought it fit to establish their own military industries for production of aircraft, tanks, armoured vehicles, artillery, warships and missiles in unceasing bouts of one-upmanship. It may well be., as the World Bank President, Mr. Barber Conable laments, that developing countries spend $200 billions on the military. Without in any way holding any brief for all the skewed priorities developing countries are capable of, the money they spend on Defence is still only 15 per cent of the more than $ 1200 billions i year (or $ 3 billions each day) spent on the manufacture of arms and armaments and i ii running military, based industries. (It should be remembered that the figure may well be on the lower side for, as the World Bank points out, governments are prone to understate and conceal the actual outlay on this deadly item).

Undeniably, the preoccupation shown by some of the poorer countries with arms build-up is indefensible- for instance, Africa, where almost every problem is more acute than elsewhere and most of the world's poorest live, spends 14 per cent or more of the GNP on the military, besides indulging its whim for constant internecine feuds. Even so, the per capita expenditure on armed forces is still only $ 43 in developing countries as against $ 524 in developed countries as a whole, North America alone topping the list at nearly $ 1000 per capita.

It is the industrial countries, which are responsible for 97 per cent of weapons exports, the U.S. and the USSR between themselves accounting for 72.5 per cent. Two-thirds of the exports originate from NATO nations and 44 per cent from the U.S. The U.S. Congress research service has found that the country encourages bankrupt States to buy weapons, which they often do not need, paying with money which they often do not have! In 1982-84, American aid for Africa rose by 40 per cent, but this was left far behind by sales and donations of arms which went up by 150 per cent in the same period, Mr. Conable will have only himself to blame for sounding sanctimonious if he forgets, while cautioning the Third World to go easy on military spending, the preponderant role of the industrial countries in taking their poor brethren down the military path by sometimes thrusting arms down their throats.

That said, the issue raised has to be squarely faced. There is no gainsaying the deleterious impact of Defence expenditure on the overall investment and savings, agricultural and industrial production, and economic growth and development in developing countries. There is ample evidence of its affecting

TAKSHSHILA

availability of resources for social services (including such vital areas as education and health). A U.N. study has disclosed that an average of two working places can be created in civilian sectors for every employee in the military sector. In the U.S. the job increase by diversion of $ 1 billion from the military to the civilian sector has been computed to be as high as 51,000.

The monstrous drain of human and material resources on weapons of warfare and plans of destruction is so mind boggling that it may make no dent on the consciousness of most laymen unless broken into spine -chilling deprivations flowing from it.

One can therefore, readily agree with the declaration of eminent public men and renowned thinkers from all over the world who gathered at the UN headquarters a few years ago for a symposium on 'Survival in the Nuclear Age". They said: "The consequence of failure to control the arms race has been more confrontation and distrusts and the priority given to security issues has had unfortunate results not just for detente between East and West but also for North-South cooperation. Governments should plan and prepare for a process of transfer of resources from military to civil uses." It is time, too, for, to quote Alva Myrdal, "More and more States are buying more and more insecurity at a higher and higher ' price" and the pernicious paradox of the common people's craving in every country for peace and for basic necessities coexisting with their government's craze for arms continues.

Is it possible to rouse the conscience of governments and mobilize their "moral 'reserves" towards a consummation so devoutly wished and so consistently elusive? The examples of China, the USSR and Japan offers a semblance of hope. The share of GNP used in china for military purposes has fallen perceptibly from 13 per cent in the Seventies to scarcely 7 per cent in 1987, the resources thus released being channeled for activities like reforestation, family planning and agricultural development-On May 30 this year, the Soviet president, Mr.-Mikhail Gorbachev announced an across-the-board cut of 14 per cent in military expenditure next year, earmarking the funds thus obtained for improving social conditions. Japan has risen to be a formidable economic power without any commensurate military build-up. The super powers are moving steadily towards arms reduction and they could extend the principle to reducing arms exports as well.

68. Many developing countries establish their own military industries?
(a) In order to avoid import of weapons
(b) In an effort to protect themselves from invasion
(c) So that they can become independent
(d) To complete with other countries

69. The passage points outs that developing
(a) Often displays lopsicled prioritie
(b) Are over cautious
(c)Are justified in their defence expenditure
(d) Are not responsible for their defence

70. Comparing the defence expenditure of developing countries with that of the developed ones, we find that:
(a) The developing countries spend proportionality more
(b) The per capita expenditure of developed countries is more
(c) The developing countries have a rational basis or their expenditure
(d) The developed countries spend less on a consolidated basis

71. The actual figures available about Military expenditure?
(a) Are accurate, according to the World Bank
(b) Are extremely misleading
(c) May be understatements by the governments concerned
(d) Are used by the IMF and World Bank to suit their own purposes

TAKSHSHILA

72. The problems of third world debt?
(a) Can be solved by cutting down defence expenditure
(b) May be unrelated by a bus on all defence clears with developing countries
(c) Is due to the production of surplus arms by developed countries.
(d) Cannot be tackled by ignoring the arms imports by developing countries.

73. The irony referred to by the writer, lies in the fact that?
(a) Countries which are starring should go in for arms billet up
(b) Developing countries aim at self-sufficiency in production of arms
(c) The poorer countries spend more on arms than the industrial countries
(d) The industrial countries call for reduced military spending

74. The full Magnitude of problem under discussion?
(a) Strikes home only that details about deprivations caused by Military expenditure are made available
(b) Is not revealed in the official reports
(c) Cannot be understood by the layman
(d) Is underplayed by the United National Study

75. It is seen that the American Aid for Africa is
(a) Justifying its sale of arms
(b) Has no relevance to the context
(c) Did not increase so much as its sale of arms to Africa
(d) Was possible because of the American sale of arms

76. It is the opinion of great thinkers that?
(a) The arms race will be a feature of the Nuclear Age.
(b) We will have to spend more to pressure peace.
(c) It will be difficult to survive the Nuclear Age.
(d) Military expenditure should be curbed and the resources utilized for civil purposes

77. The writer feels that:
(a) Americans cannot reduce its military spending without a change of heart
(b) The example of China, Japan, and Russia will be followed by the rest of the world
(c)The industrial countries should reduce arms exports white reducing their own arms build-up
(d) the developing countries will have to set the trend in the Nuclear age.

Direction (Q. Nos.78 to 82): Each problem contains a question and two statements, which give certain data. You have to select the correct answer from (a) to (b) depending on the sufficiency of the data given in the statements to answer the questions.
Mark (a) : If statement A alone is sufficient to answer the question and statement B alone is not sufficient to answer the question.
Mark (b) : If statement B alone is sufficient to answer the question and statement A alone is not sufficient to answer the question.
Mark (c) : If statements A and B together are sufficient to answer the question but neither statement alone is sufficient.
Mark (d) : If statements A and B together are not sufficient to answer the question and additional data specific to the problem are needed.

78. What is the area of triangle ABC?
(A) The in radius is 5 cm (B) The sum of all sides of the triangle is 30 cm

79. What is the value of k in $f(x) = x^3 + 3x^2 - 5x + k$
(A) $f(-1) = 0$ (B) $(x-1)$ is not a factor of $f(x)$.

.

TAKSHSHILA

80. What is the value of sec θ?
(A) θ is an acute angle (B) cos θ = 5/6.

81. If mode = 3 what is mean
(A) median < mean (B) Median = 2

82. What is the value of x?
(A) $x + y^2 = 10$ (B) $y^4 = 16$

Direction for Question 83-87. The following table gives the results of 5 schools:

School	Number of Students scoring less than 60% marks	Total No. of students
A	230	550
B	190	475
C	250	600
D	150	350
E	170	450

83. Total No. of students scoring more than 60% is:
(a) 1440 (b) 990 (c) 1340 (d) 1435

84. Which school has the lowest percentage of students scoring less than 60%
(a) A (b) E (c) C (d) B

85. Which school has the second lowest percentage of students scoring less than 60%.
(a) B (b) E (c) C (d) A

86. What is the percentage of students scoring more than 60% is school 'C'?
(a) 41.5% (b) 63% (c) 58% (d) 48%

87. Which school has the highest percentage of students scoring more than 60%.
(a) E (b) D (c) C (d) B

Directions for Question Nos. 88-89: In each of the following questions, four words have been given, out of which three are alike in same manner and the fourth one is different. Choose odd man out.

88. (a) Spectacles (b) Goggles (c) Binoculars (d) Microphone

89. (a) Engineer (b) Architect (c) Mechanic (d) Manson

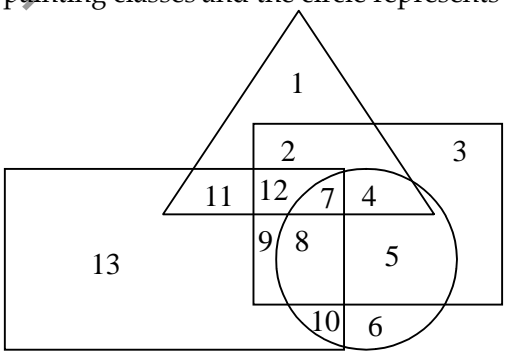

Direction for Question Nos. (90-94): In the following figure, the square represents those who are attending drawing classes the triangle represents the students who have joined the music classes, the rectangle represents the painting classes and the circle represents the dance classes.

TAKSHSHILA

90. Which number represents the students who have music, drawing and painting?
(a) 7 (b) 13 (c) 9 (d) 4

91. Number 5 represents the set who have
(a) dance and drawing (b) music and dance
(c) music and drawing (d) painting and dance

92. Which number represents the set who have drawing and painting?
(a) 7 (b) 8 (c) 13 (d) 9

93. Which number represents the students with all the four hobbies ?
(a) 11 (b) 8 (c) 13 (d) 7

94. Which number represents the students who have printing and dance?
(a) 9 (b) 10 (c) 7 (d) 13

95. Bread is related to Wheat is the same way as Brick is related to ------
(a) day (b) fire (c) cement (d) building

Directions for questions nos. 96 to 98: These questions are based on the following definition of operators.
Δ means greater than % means less than □ is equal
= is not equal to + is a little more than x is little less than.

96. p Δ q and q + v, then
(a) r + p (b) p % r (c) r % p (d) p + r

97. If r = p and p = q then
(a) q Δ p (b) r □ p (c) q = r (d) None of these

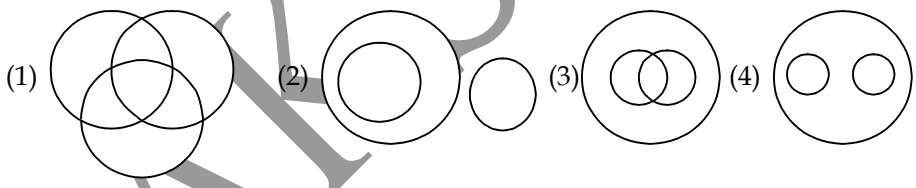

Direction for question nos. 98-102: Which of the following diagrams best represents the relationship between the items given in each of the following questions?

98. Algebra, trigonometry, mathematics.
(a) 1 (b) 2 (c) 3 (d) 4

99. Car, jeep, four wheelers.
(a) 1 (b) 2 (c) 3 (d) 4

100. Pigeons, birds, dogs
(a) 1 (b) 2 (c) 3 (d) 4

101. Sun, star, moon
(a) 1 (b) 2 (c) 3 (d) 4

102. Student, soccer players, cricket fans
(a) 1 (b) 2 (c) 3 (d) 4

TAKSHSHILA

103. Land of white elphant is
(a) Kenya (b) Burma (c) India (d) Thailand

104. The highest dam in the world is
(a) Bhakra (b) Grorple dixence (c) Inguri (d) Nurek

105. Official reports of the British government are called
(a) Blue Books (b) Grey Books (c) Green Books (d) White Books

106. The disputed Black Sea fleet was divided
(a) Ukraine and Russia (b) Georiga and Ukraine
(c) Rumania and Russia (d) Bosnia and Croalia

107. The tip of the lead pencil is made up of
(a) Lead (b) Carbon (c) Graphite (d) Zinc

108. A panchayat Samiti at the block level is only
(a) an advisory body (b) a consultative comunitee
(c) a co-ordinating and superavisory authority (d) an administrative authority

109. Ordinary panchayats can try civil suits up to the value of
(a) no limit (b) Rs.500 (c) Rs.200 (d) cannot by any amount civil suit

110. Gandhiji's preference for national language was for
(a) Hindustani (b) English (c) Hindi (d) Urdu

111. Rabindra Rangshala, said to be one of the world's largest open-air theatres, is located in?
(a) Delhi (b) Bhopal (c) Kolkatta (d) Hyderabad

112. The most important source of irrigation in India is
(a) wells (b) tanks (c) canals (d) tube wells

113. The hottest time of the day is
(a) 12.00 am (b) 1.00 pm (c) 3.00 pm (d) between 2.00pm and 4.00pm

114. The vast and hot gaseous mass is called
(a) Sun (b) Planet (c) Moon (d) Earth

115. The duration of the period of exactly 24 Hours is called
(a) Solar day (b) Lunar day (c) Sidereal day (d) apparent day

Directions for Question Nos. 116-118: In each of the following questions there are problem figures marked A, B, C, D etc., followed by answer figures named (a), (b), (c) and (d). Choose the right answer from the given options, which best completes into the series.

116.

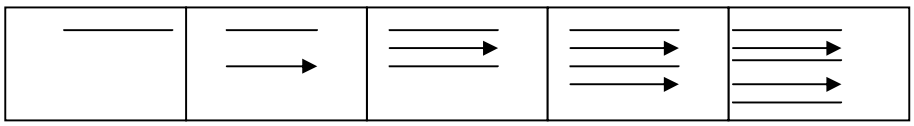

PROBLEM FIGURES:

A B C D E

TAKSHSHILA

ANSWER FIGURES

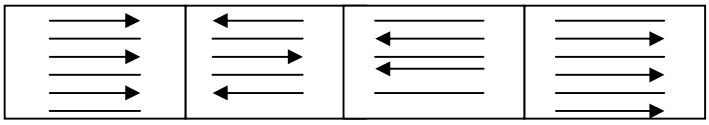

(a) (b) (c) (d)

117.

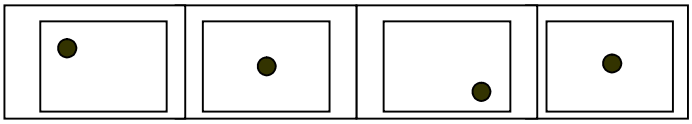

PROBLEM FIGURES

A B C D

ANSWER FIGURES

(a) (b) (c) (d)

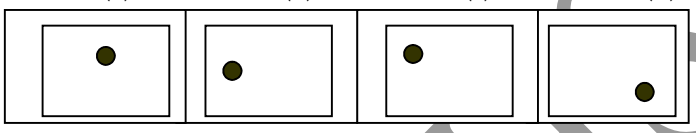

118. PROBLEM FIGURES

A B C D

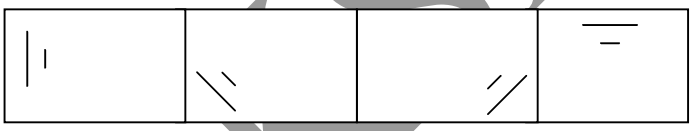

ANSWER FIGURES

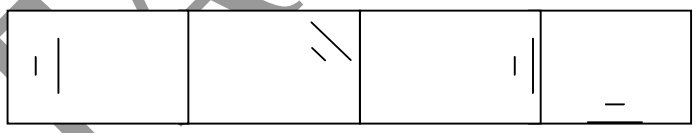

(a) (b) (c) (d)

Direction for Question Nos. 119-120: In the following picture, a piece of paper is folded as shown in A, B and C and is punched. The paper when unfolded looks like:

119. A B C

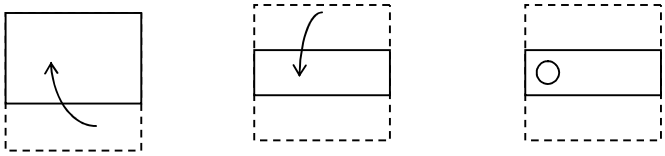

TAKSHSHILA

(a) (b) (c) (d)

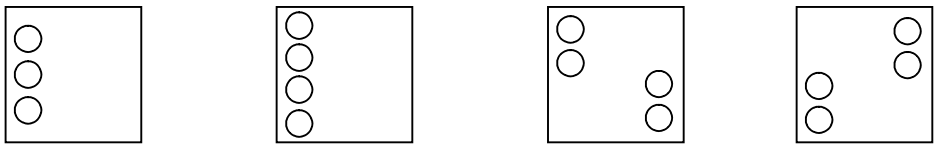

120. A B C

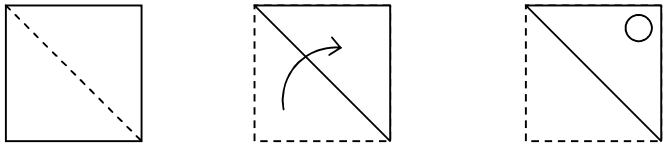

(a) (b) (c) (d)

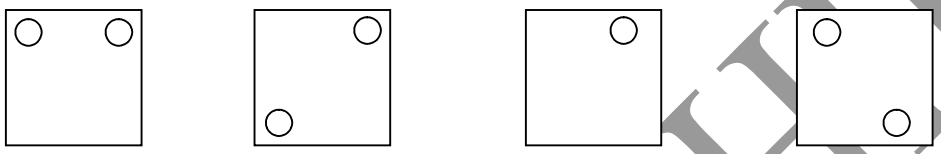

TAKSHSHILA