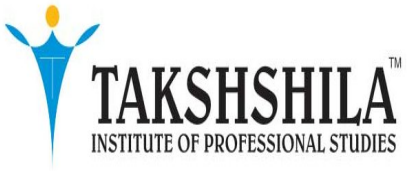

NID PRACTICE TEST- PGDPD

Total Sections: 03 Total Marks : 100

SECTION I

Q.1 Choose a social problem related to ladies in Indian Society that the local television channel wishes to convey **Marks-10**

Task: Explain the subject on a Banner
Task: Add Title to your Banner
Task: Write phrase to your Subject Banner

Banner Space

Banner Phrase: …….

TAKSHSHILA

Q.2 Draw two objects which can be used both horizontal and vertically. Like for example a badminton racket can be played in both horizontal as well as vertical direction. **Marks 10**

Draw here object No. 1

Draw here object No. 2

TAKSHSHILA

Q.3

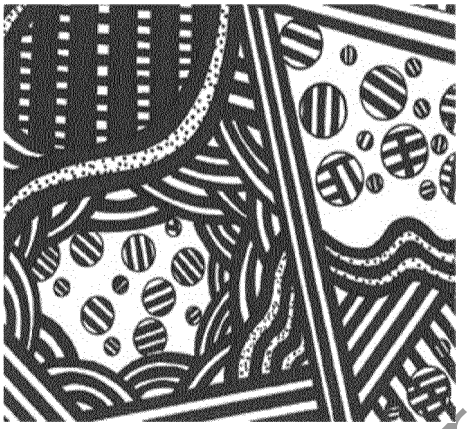

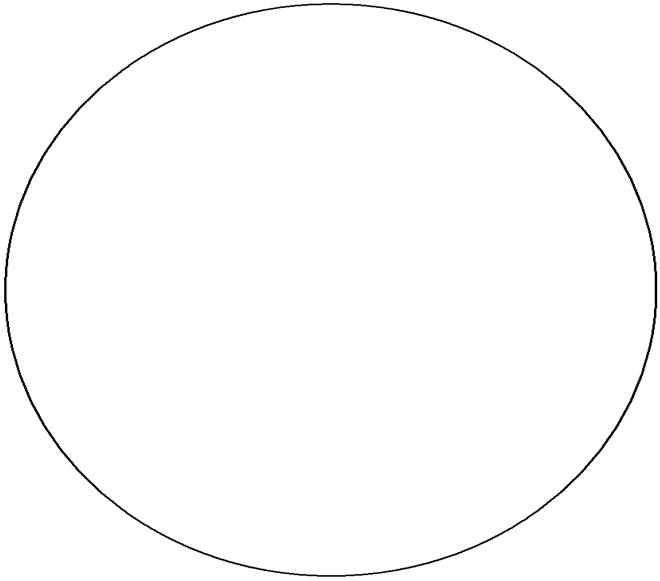

Complete the given pattern such that it becomes attractive table mat for an elliptical glass table in a room

Marks-5

TAKSHSHILA

Q.4 Complete the objects given below to produce the real object and render it with black colour only.

Mark 10

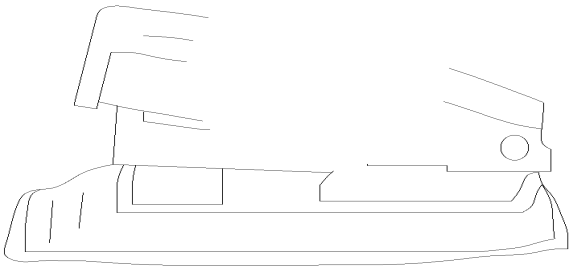

Object-1

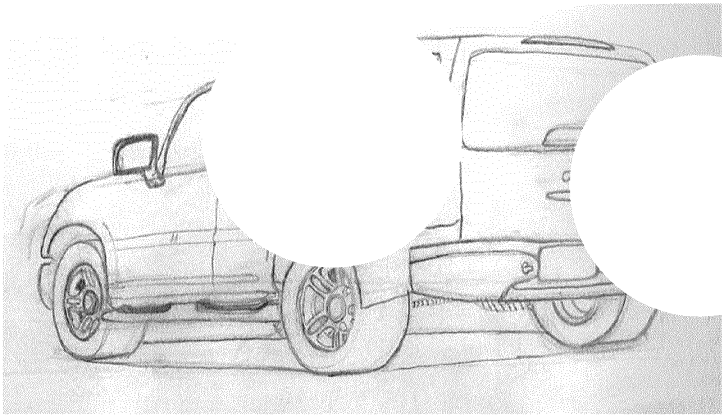

Object-2

TAKSHSHILA

Draw here object No. 1

Draw here object No. 2

TAKSHSHILA

Q.5 Draw a lady preparing Tea in a Kitchen at evening 5'o Clock. **Mark.15**

TAKSHSHILA

SECTION II

Q.1

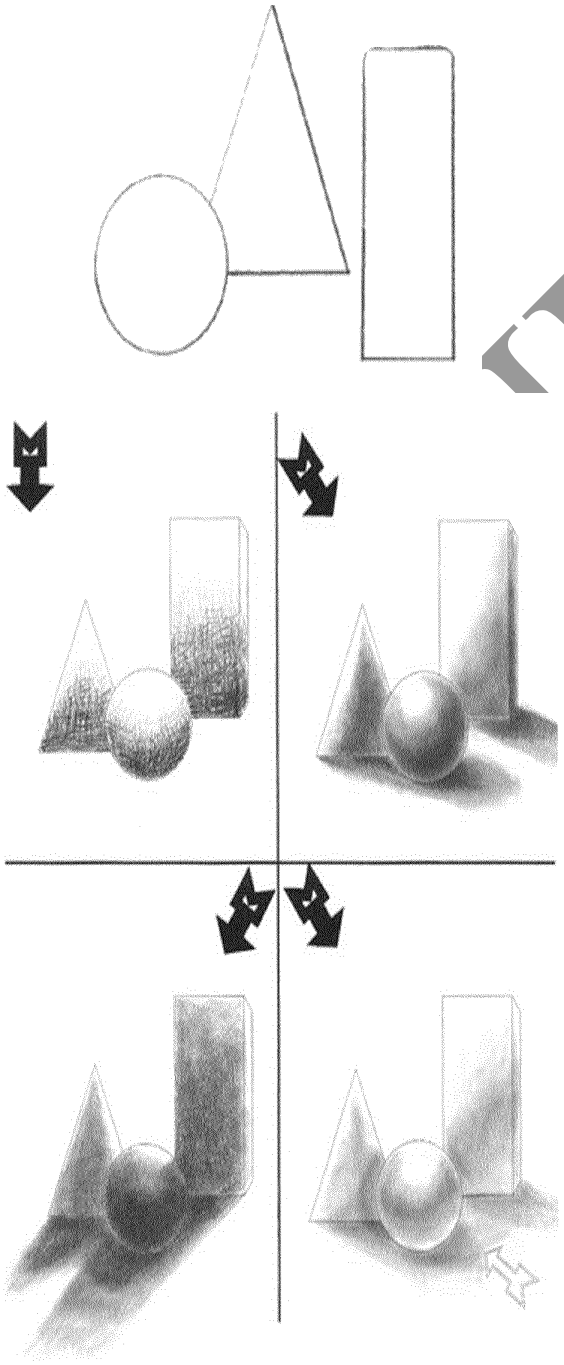

Colour the composition with primary colours; then color the same picture as per the light falling and shadow being casted by in its four different angles. **Marks 10**

TAKSHSHILA

TAKSHSHILA

Q.2 you are given logos. Write the name of the object related to the logo in the space provided and draw the object in the box given below. **Marks-15**

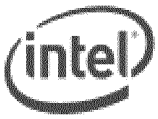

_____

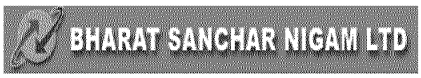

_____

TAKSHSHILA

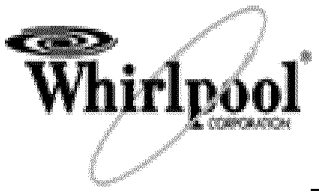

Q.3

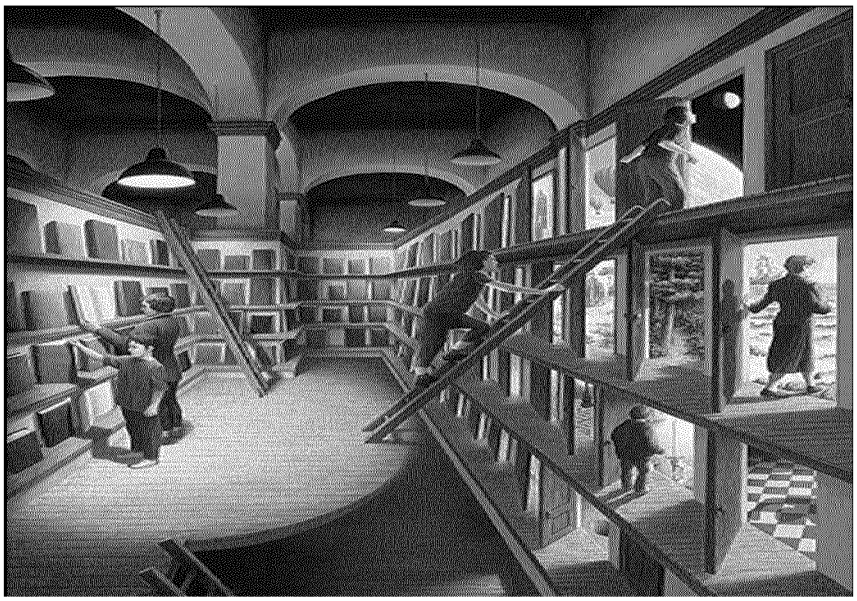

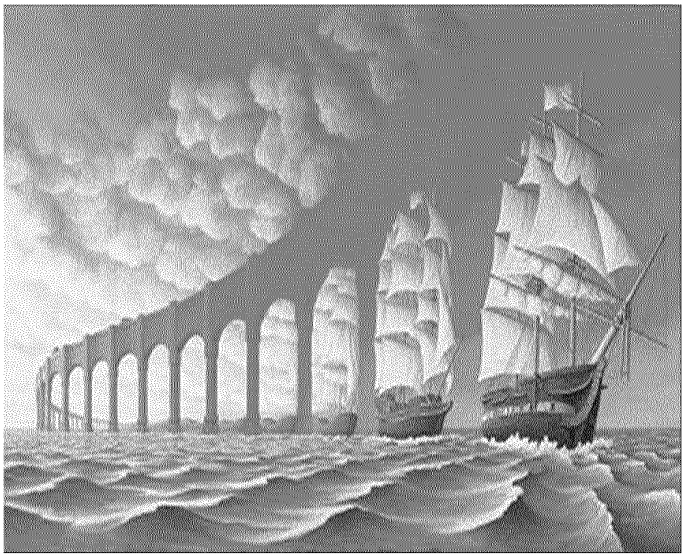

Write in 250 words about what principals of design does the picture below follow. After completing the write up give a title to subject matter. (Choose any one) **Marks -15**

TAKSHSHILA

TAKSHSHILA

Q.4 Choose any one of the following, explain it in five sentences. Draw and colour your composition.

Mark 10

a) Any two limbs of human body
b) A fruit basket and water jug on a dining table
c) A railway platform in one point perspective

TAKSHSHILA

TAKSHSHILA

SECTION III

ANSWER ANY FIVE QUESTIONS:

Q.1 As lightness Vs Darkness, which is the correct colour pair which speaks so?

(a)Yellow Vs Orange (b) White Vs Black
(c) Blue Vs Purple (d)Red Vs Green

Q.2 Three out of given choices are subtractive primary colour. Identify the additive primary colour?
(a)Cyan (b)Red
(c)Magenta (d)Yellow

Q.3 Pure, Brilliant colours can be mixed with their complements to create?
(a)warm colour (b)neutral colour
(c)cool colour (d) analogous colour

Q.4 What is hue?
(a) a neutral colour (b)the lightness or darkness of the colour
(c)a bright colour (d)the name of the colour

Q.5 Additive colour is the colour of?
(a)pigments (b)light
(c)objects (d)rainbows

Q.6 When added the seven colours of rainbow will make?
(a)black (b)white light
(c) a mess (d) a double rainbow.

TAKSHSHILA